# Thermal Insulation Investigation

My Question

.....

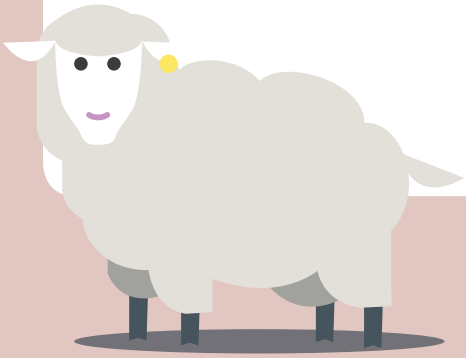

My Plan

.....

.....

.....

.....

.....

What are the possible variables in this investigation?

Which variable will I change? .....

Which variable will I measure? .....

Which variables will I keep the same? .....

.....

.....

.....

## Results

| Time Elapsed (minutes) | Temperature (°C) Wool | Temperature (°C) _____ | Temperature (°C) _____ | Temperature (°C) _____ |
|---|---|---|---|---|
| | | | | |
| | | | | |
| | | | | |
| | | | | |
| | | | | |
| | | | | |
| | | | | |

Discuss your results with someone who tested different materials from you.

Think about:

- Which cooled down the most?
- What material was it covered with?
- What does this mean?

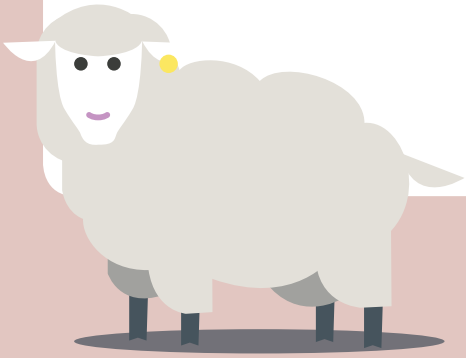

Draw a line graph to show your results.

# Waterproof properties Investigation

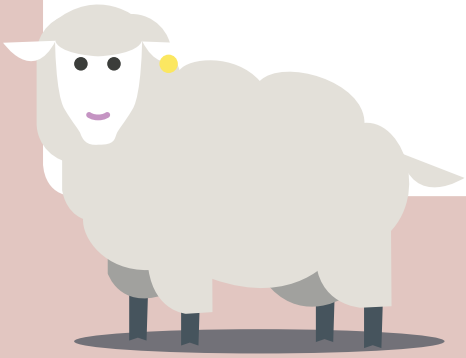

My Question

.....

My Plan

.....

.....

.....

.....

.....

What are the possible variables in this investigation?

Which variable will I change? .....

Which variable will I measure? .....

Which variables will I keep the same? .....

.....

.....

.....

## Results

| Fabric | Time taken for 20 ml of water to pass through the fabric (seconds) | Observations |
|---|---|---|
| | | |
| | | |
| | | |
| | | |

Discuss your results with someone who tested different fabrics from you.

Think about:

- Which material allowed 20 ml to pass through it the slowest / fastest?
- Was it the same material for each group?
- If you tested a range of wool products, did it make a difference whether the wool was felted or woven?
- What does this mean?

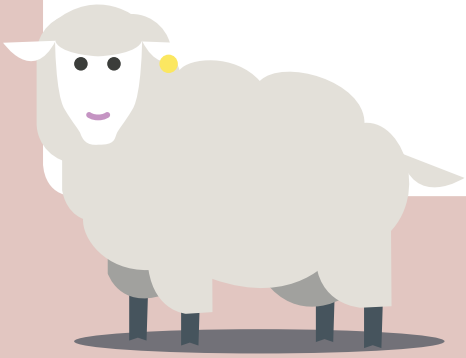

Draw a bar chart to show your results.

# Sound insulation Investigation

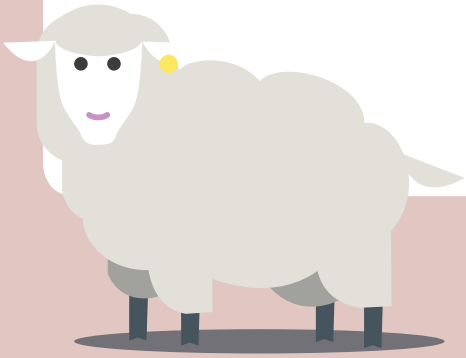

My Question

.....

My Plan

.....

.....

.....

.....

.....

What are the possible variables in this investigation?

Which variable will I change? .....

Which variable will I measure? .....

Which variables will I keep the same? .....

.....

.....

.....

## Results

| Fabric | Sound dB level<br>**or**<br>distance heard from |
|---|---|
| | |
| | |
| | |
| | |

Discuss your results with someone who tested different fabrics from you.

Think about:

- Which material reduced the sound level by the most?
- Which material allowed you to hear the sound at the greatest distance away?
- Was it the same material for each group?
- If you tested a range of wool products did it make a difference if the wool was felted or woven?
- What does this mean?

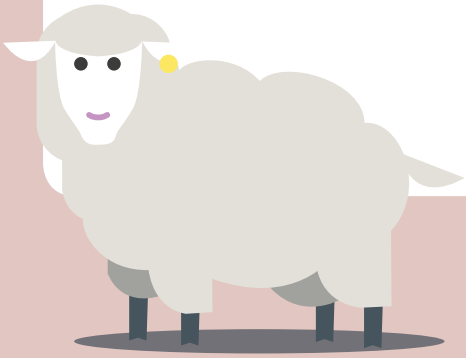

Draw a bar chart to show your results.